Mathe Online-Schule

Addieren bis 20. Berechne!

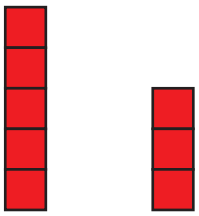

5 + 3 = ☐

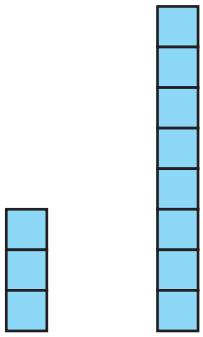

3 + 8 = ☐

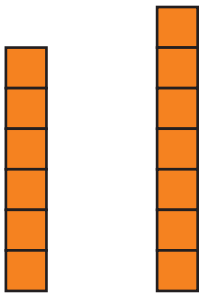

6 + 7 = ☐

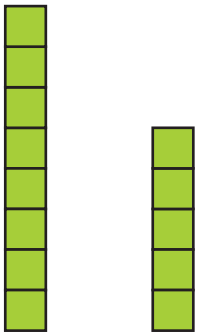

8 + 5 = ☐

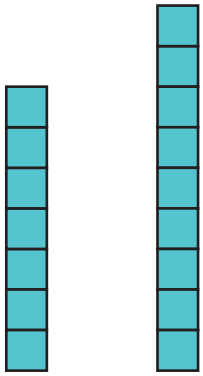

7 + 9 = ☐

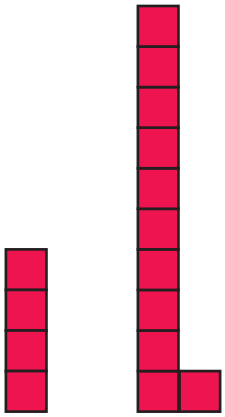

4 + 11 = ☐

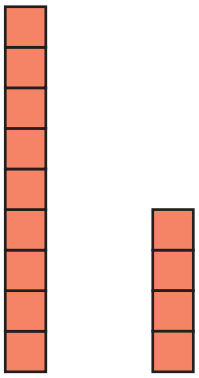

9 + 4 = ☐

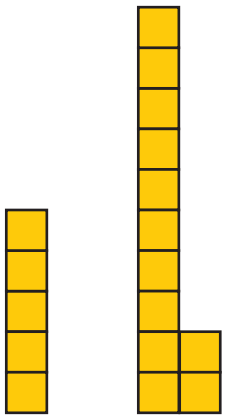

5 + 12 = ☐

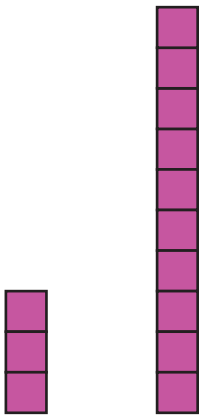

3 + 10 = ☐