Mathe Online-Schule

Teile die Formen in 2 gleiche Gruppen.

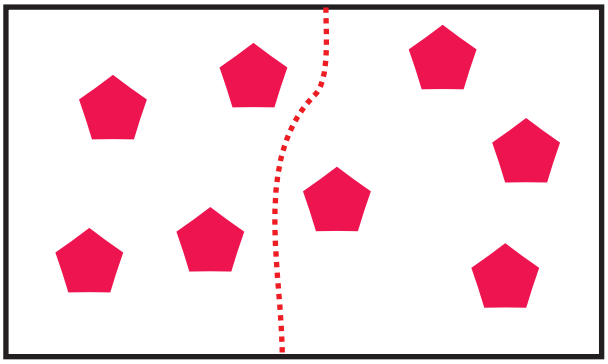

8 = 4 + ☐

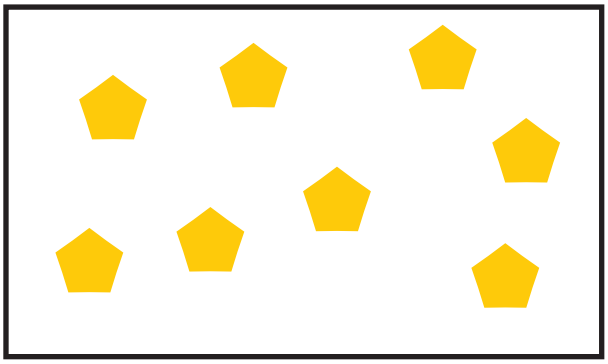

☐ = ☐ + ☐

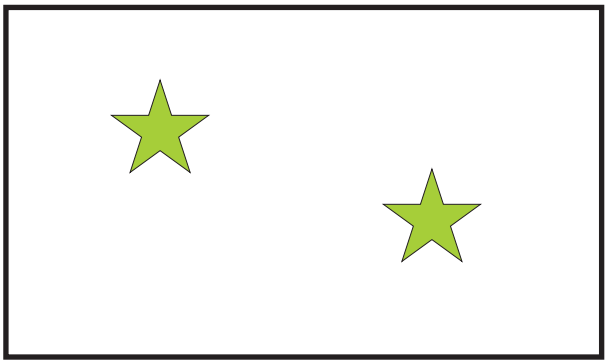

☐ = ☐ + ☐

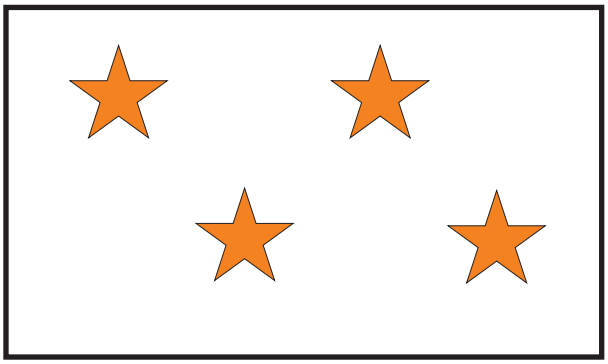

☐ = ☐ + ☐

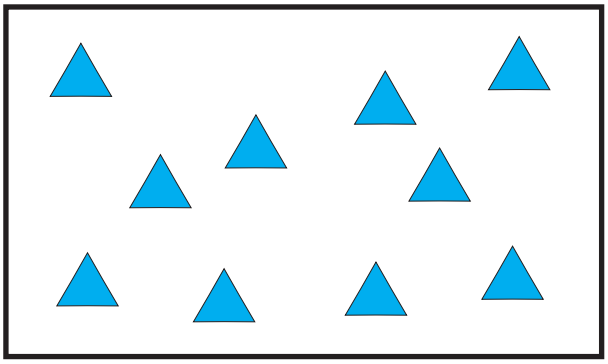

☐ = ☐ + ☐

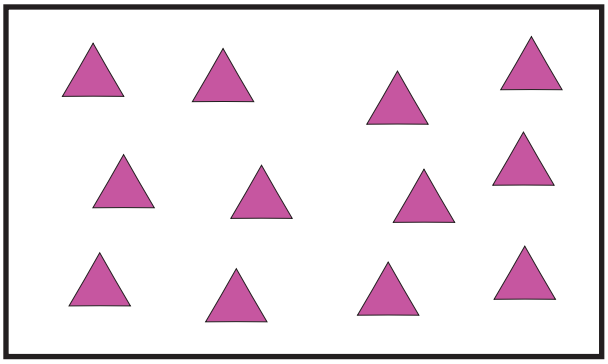

12 = ☐ + ☐

Copyright 2016 Artmedia • www.kleineschule.com.de